267360 KS1 MaBklt L3.qxp 7/11/06 10:30 am Page 1

Key stage 1

Mathematics booklet

2007

Name

Score

Level

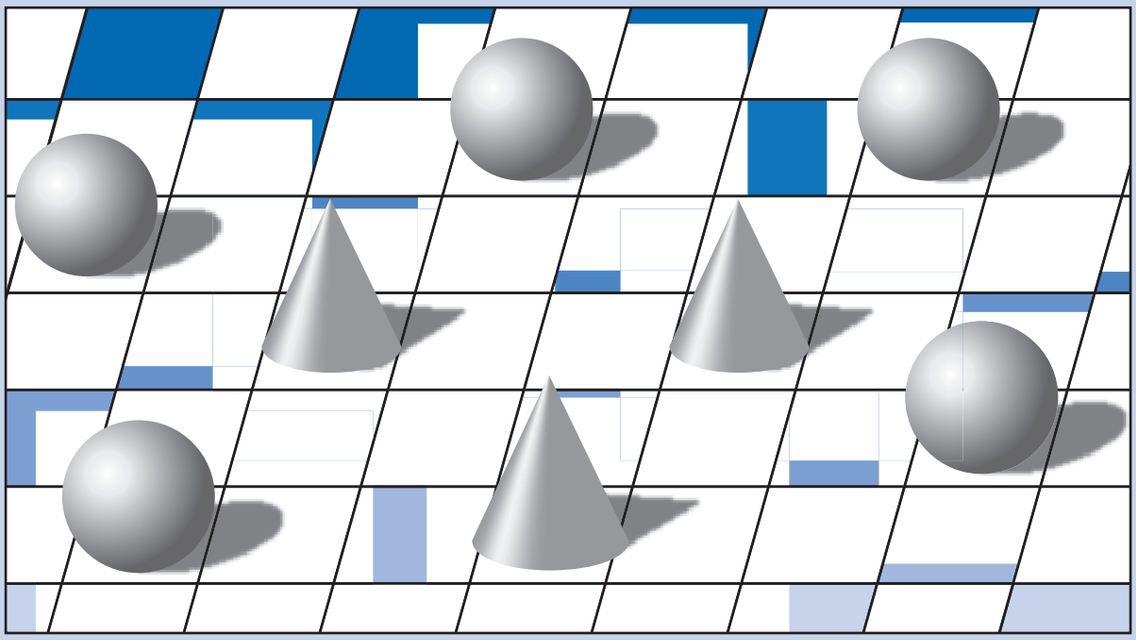

Level 3

Sourced from SATs-Papers.co.uk

https://www.SATs-Papers.co.uk

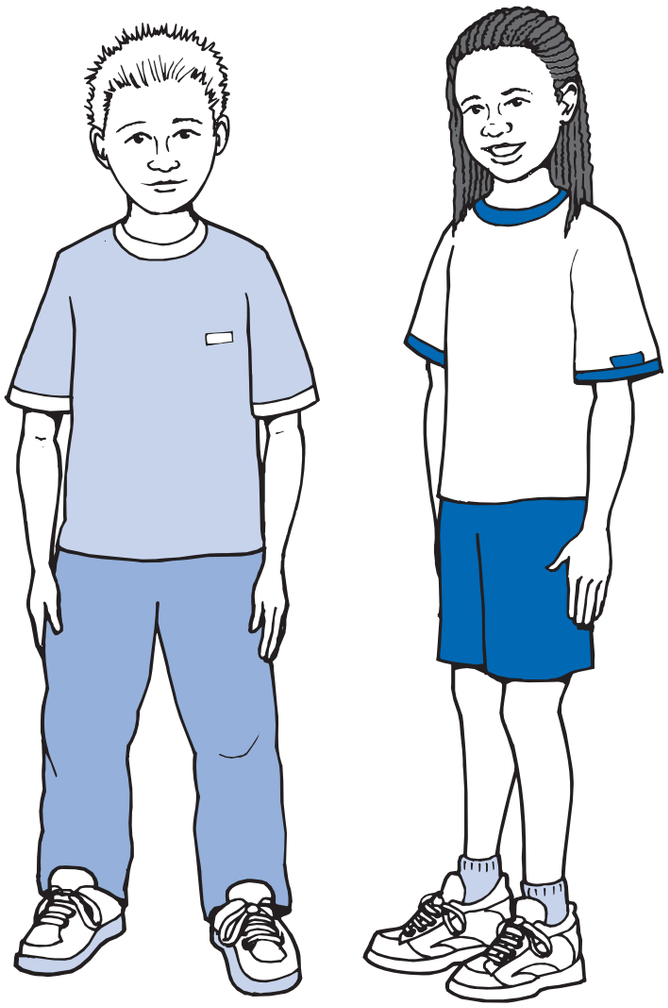

Jack Kemi

Sourced from SATs-Papers.co.uk https://www.SATs-Papers.co.uk

Practice question

a

b

Sourced from SATs-Papers.co.uk https://www.SATs-Papers.co.uk

2

cylinder

cube

pyramid

cuboid

c

3

d

Sourced from SATs-Papers.co.uk https://www.SATs-Papers.co.uk

4

:

e

5

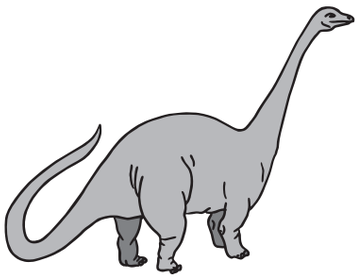

£8.50

£

f

Sourced from SATs-Papers.co.uk https://www.SATs-Papers.co.uk

Practice question

Write the missing numbers.

79 = 70 + ☐

23 = ☐ + 3

6 Write the missing numbers.

361 = ☐ + 60 + 1

945 = 900 + ☐ + 5

Sourced from SATs-Papers.co.uk https://www.SATs-Papers.co.uk

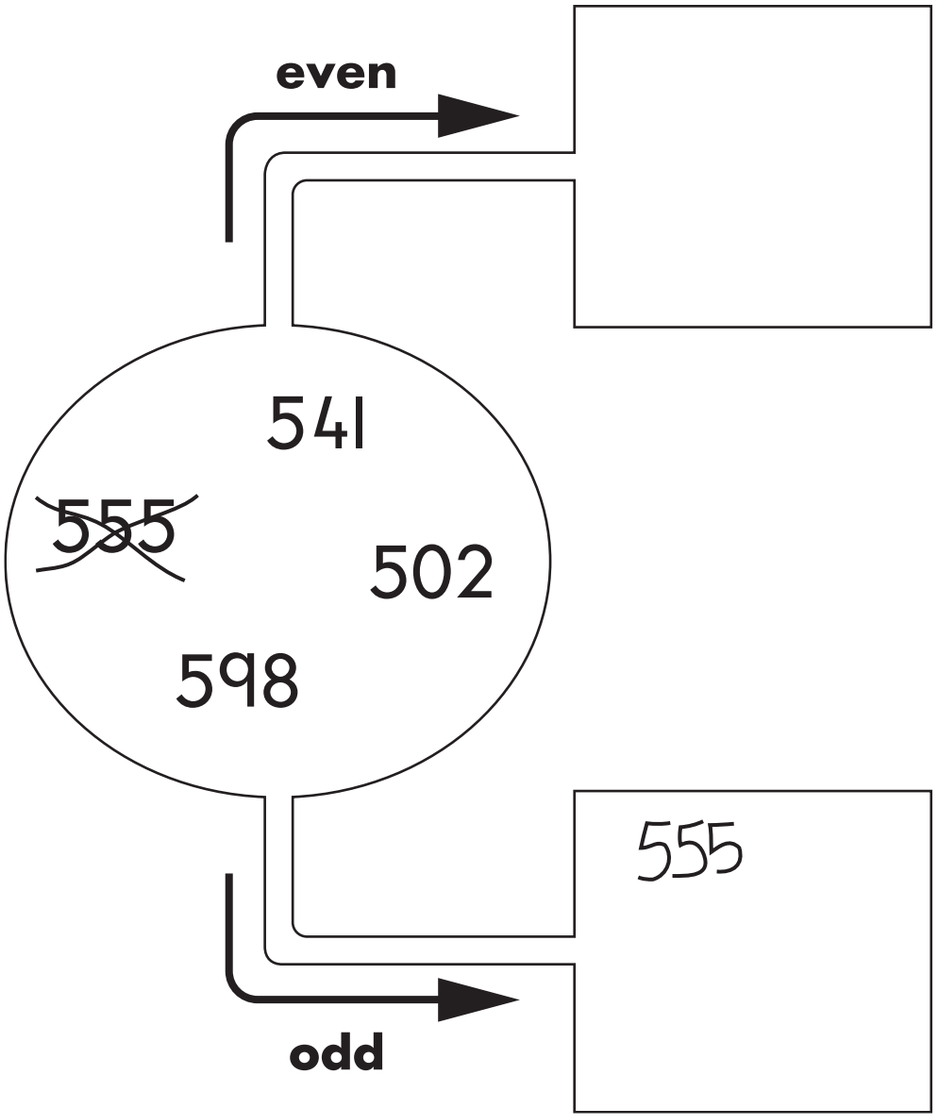

7 Write the numbers in the correct places on the diagram.

One is done for you.

Sourced from SATs-Papers.co.uk https://www.SATs-Papers.co.uk

8 Complete the table.

The first row is done for you.

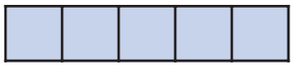	1 × 5	5
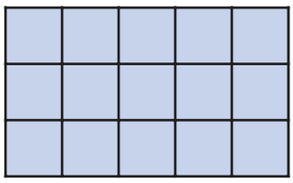	3 × 5	
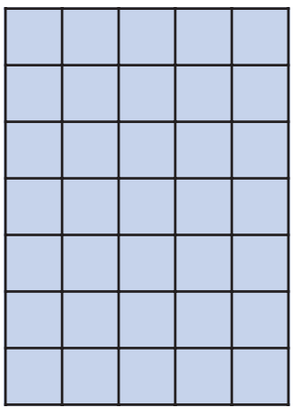		35

Sourced from SATs-Papers.co.uk https://www.SATs-Papers.co.uk

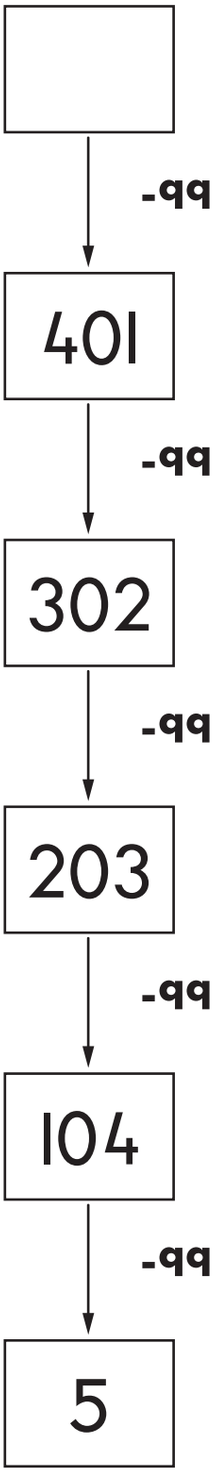

q Write the missing number in this sequence.

Sourced from SATs-Papers.co.uk https://www.SATs-Papers.co.uk

10 Write numbers in the boxes to make this correct.

60 + ☐ = **100** = 20 + ☐

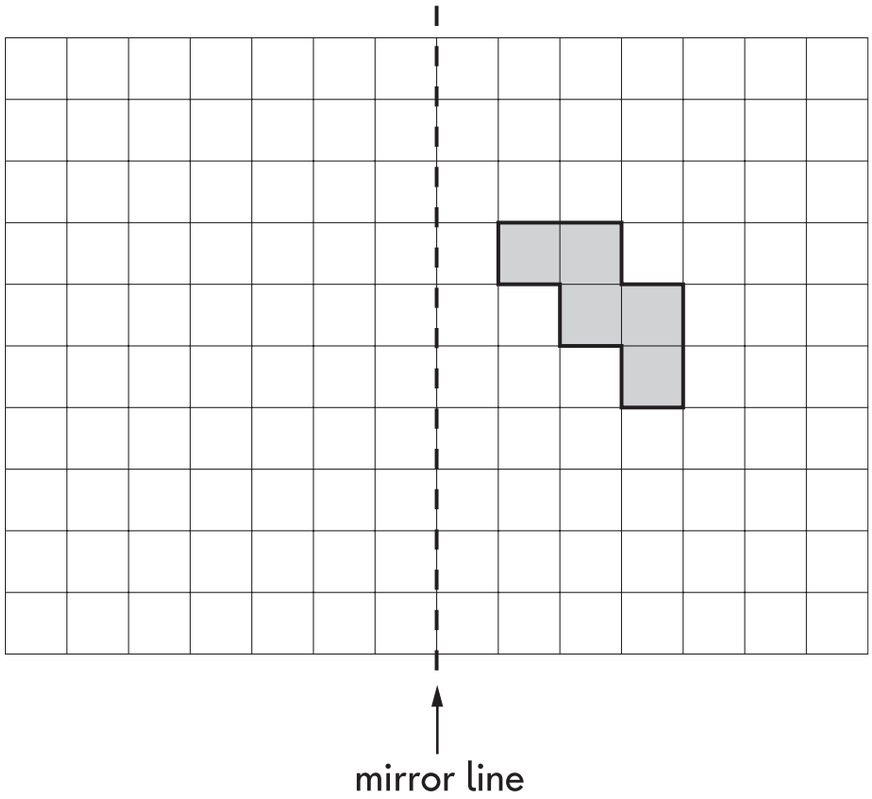

11 Draw the reflection of the shape in the mirror line.

You may use a mirror.

Sourced from SATs-Papers.co.uk https://www.SATs-Papers.co.uk

12 Some children counted the number of books and CDs at home.

	Books	**CDs**
Jim	72	52
Ryan	21	49
Lucy	62	32
Dan	48	48
Sara	28	56

a Two children have **fewer** CDs than books.

Which children?

and

b Who has **twice** as many CDs as books?

Sourced from SATs-Papers.co.uk https://www.SATs-Papers.co.uk

13 Write numbers in the boxes to make this correct.

$$30 \div \square = \square$$

14

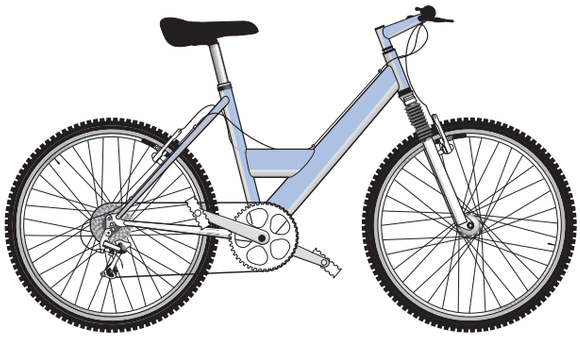

Jack wants to buy a bike that costs **£107**

He saves **£10** each Saturday.

How many Saturdays will it take him to save enough to buy the bike?

Saturdays

Sourced from SATs-Papers.co.uk https://www.SATs-Papers.co.uk

15

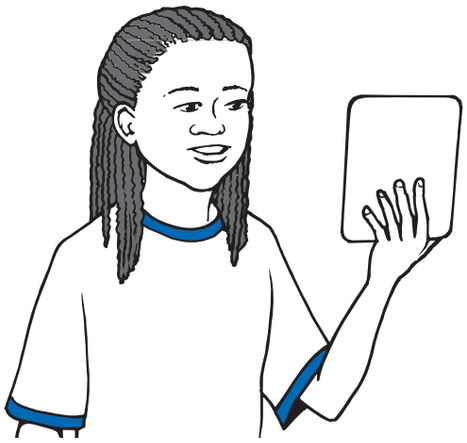

Kemi is looking at a number on a card.

She **doubles** the number then **adds 3**

Her answer is **15**

What number is she looking at?

Sourced from SATs-Papers.co.uk https://www.SATs-Papers.co.uk

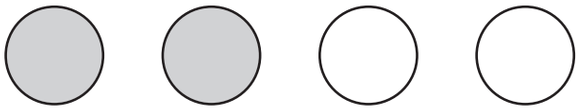

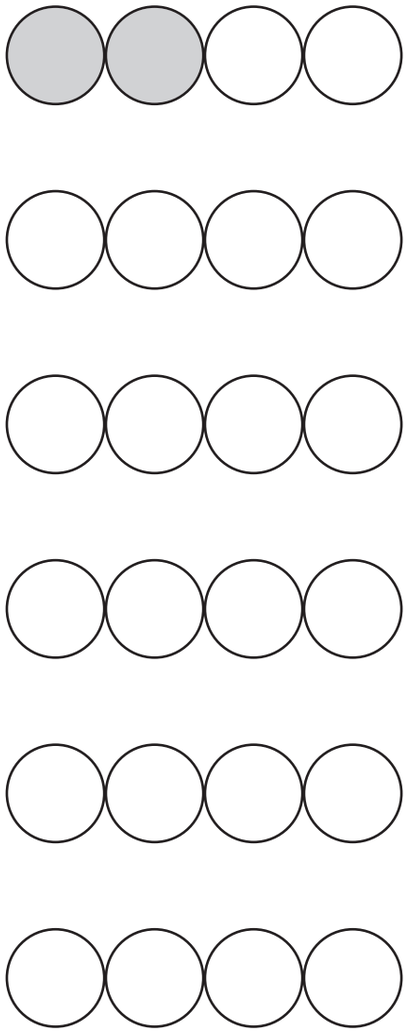

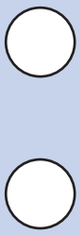

16 Kemi has two grey and two white counters.

Show **all** the different ways she can put them in a line.

One is done for you.

Sourced from SATs-Papers.co.uk https://www.SATs-Papers.co.uk

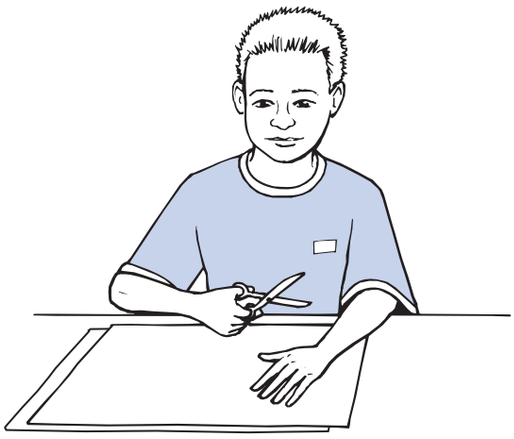

17 Jack is making cards.

One sheet of paper makes **15** cards.

Jack uses **5** sheets of paper.

How many cards does he make? cards

Sourced from SATs-Papers.co.uk https://www.SATs-Papers.co.uk

18 Here are some numbers.

307 249 355 297 311

Write **one** of the numbers in the box to make this correct.

The number ☐ rounded to the nearest **10** is **300**

Sourced from SATs-Papers.co.uk https://www.SATs-Papers.co.uk

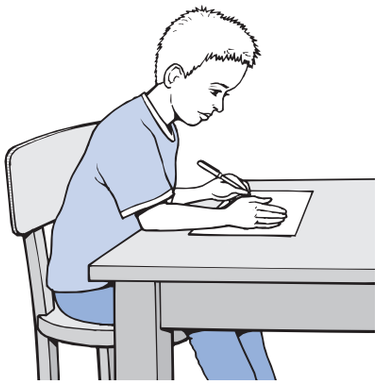

19 Jack worked out the correct answer to **50 × 4 × 2**

His answer was **400**

Show how he could have worked out his answer.

400

Sourced from SATs-Papers.co.uk https://www.SATs-Papers.co.uk

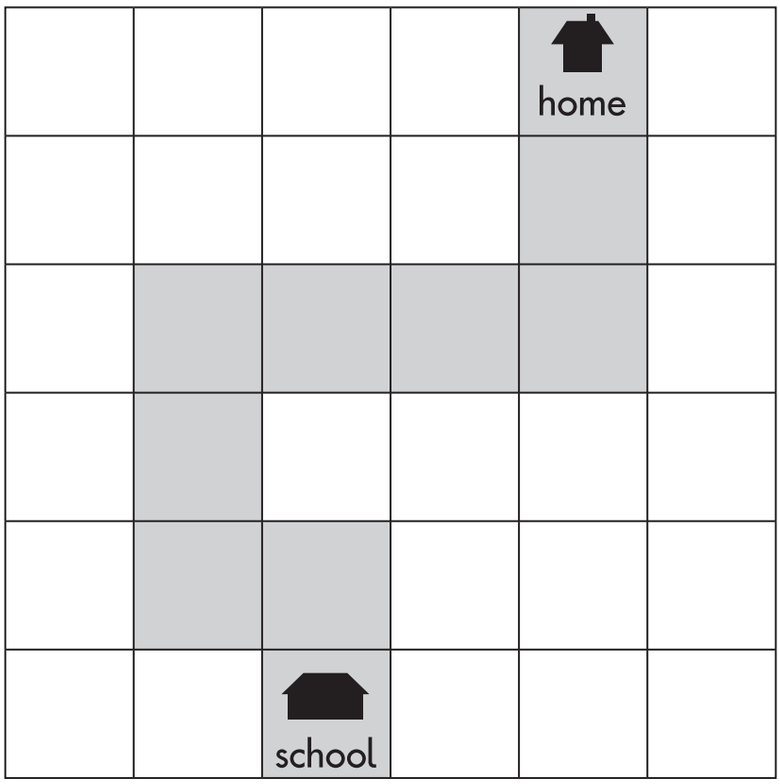

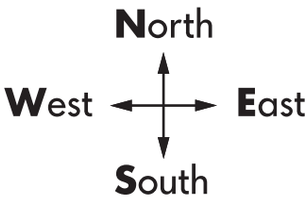

20 Look at the map.

Jack walks along the path from home to school.

Complete the route that Jack walks.

home

S2

W3

_____

_____

_____

school

Sourced from SATs-Papers.co.uk https://www.SATs-Papers.co.uk

21

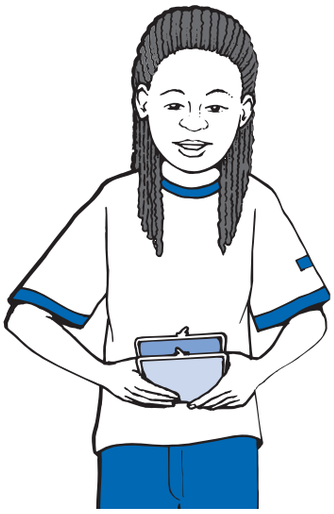

Kemi has **only two coins** in her purse.

Tick (✓) **all** the amounts **she could have** in her purse.

23p 20p 25p

22p 26p

Sourced from SATs-Papers.co.uk https://www.SATs-Papers.co.uk

22 Write the total.

175 + 65 =

23

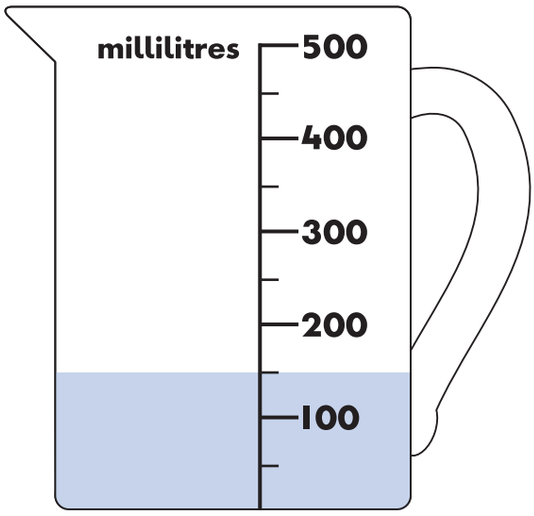

Kemi needs **450** millilitres of water.

How much **more** water does she need to put in the jug?

millilitres

Sourced from SATs-Papers.co.uk https://www.SATs-Papers.co.uk

24

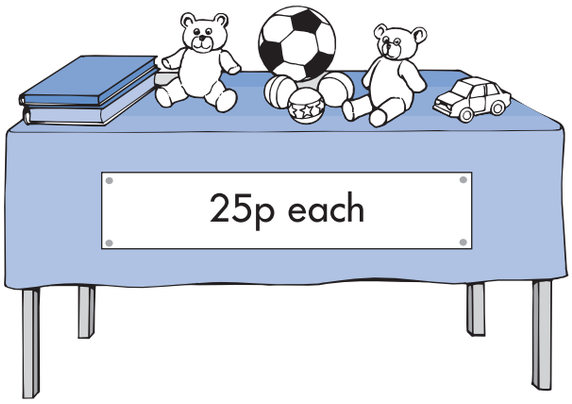

Each toy costs **25p**

Jack buys **6** toys.

How much **change** does he get from **£2.00**?

Show how you work it out in the box.

Sourced from SATs-Papers.co.uk https://www.SATs-Papers.co.uk

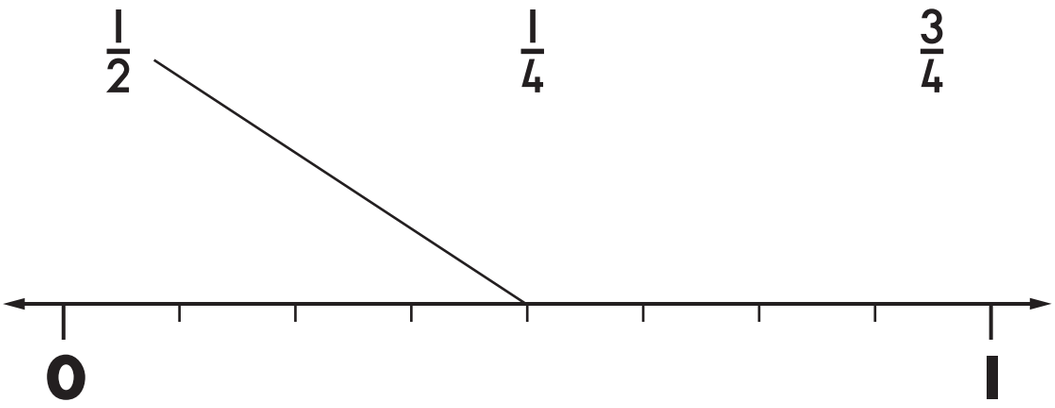

25 Look at the number line.

Join each fraction to the correct place.

One is done for you.

Sourced from SATs-Papers.co.uk https://www.SATs-Papers.co.uk

26 Write the answer.

$$253 - 138 =$$

27 What number is half of **550**?

Sourced from SATs-Papers.co.uk https://www.SATs-Papers.co.uk

© Qualifications and Curriculum Authority 2007

Sourced from SATs-Papers.co.uk https://www.SATs-Papers.co.uk